Year 4 Homework, Summer Term 1 Week 4 Support

Maths: Fun Five!

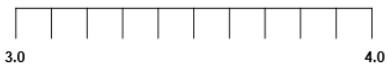

One

Place 3.8 on the number line.

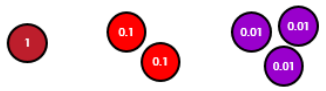

Two

Write the decimal represented:

Three

Use <, > or = to make the sentence correct.

0.52 ◯ **0.49**

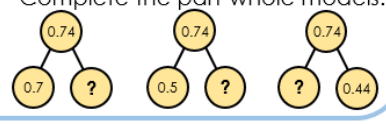

Four

Complete the part-whole models.

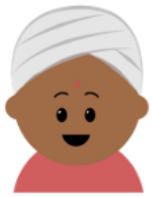

Five

True or False?

"When we divide a number by 10, we move each digit 1 place to the right."

Use a diagram to prove your answer.

Quick Comprehension: Have a go at the reading comprehension. Children should try to read the text, remember to decode any tricky or new words. Give yourself five to ten minutes to answer the questions. Some of the questions are quite tricky, so don't worry if you have to talk them through with an adult. Your parent can write your answers for you.

Spellings

future
nature
capture
picture
creature
feature
puncture
denture
fracture

SPaG Challenge in books please

Complete the sentences by adding inverted commas to each one.

I've got new spotty wellies , said Nasreen .

I'm going to explore the attic next , said Ruby .

Art is my favourite subject , said Bryony .

My mum's name is Jackie , I said .

Mushrooms are slimy and horrible , said Dan .

Times Tables Activities

Please do some of the following:

Daily times tables on TT Rockstars
Times tables training grid
Times tables wheels
Daily chanting and oral questioning

Please remember: All homework is marked in class with the children and will not have written feedback on it.

Homework is due in on the following Friday.

How to Play 'Go Fish'

4 **Aim of the game:**

15 You need to collect the most groups of cards. A group
26 of cards is four playing cards that all have the same
28 number on.

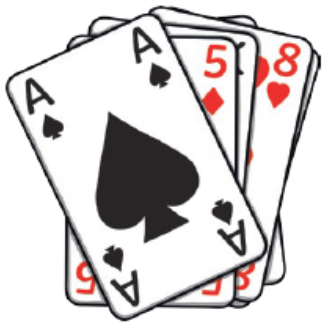

31 **How to play:**

37 1. Get a deck of playing cards.

47 2. Give each player five cards. Leave the other cards in
57 a pile, face down, in the middle of the circle.

67 3. The first player can ask any other player if they
75 have got any cards of a certain number.

86 4. If the player has got the cards, they must give them
97 to you. If they haven't, they say 'Go fish' and you
103 must take one from the pile.

109 5. Put your groups flat on the
114 table. The winner is the
119 person with the most groups
125 at the end of the game.

Quick Questions

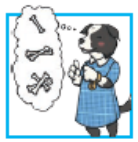

1. Number these instructions from 1 to 3 to show the order they must happen in.

   _____ Ask another player for a card.

   _____ Give five cards to each player.

   _____ Put a group down on the table.

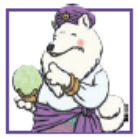

2. What might happen if someone knows that you have got lots of threes?

   _____

   _____

   _____

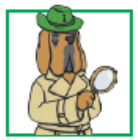

3. How might someone feel if they kept guessing incorrectly? Why?

   _____

   _____

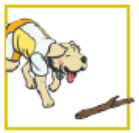

4. What do you need to do to win the game?

   _____